Name : _____ Score : _____

Teacher : _____ Date : _____

Reading a Metric Ruler

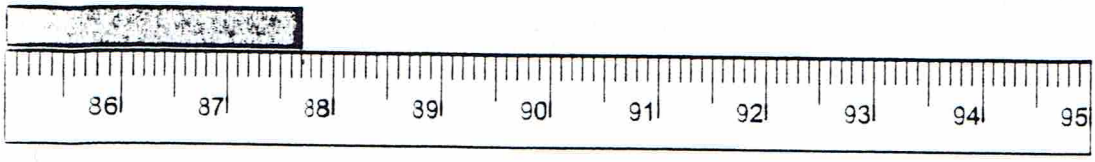

How many Centimeters ?

_____ cm
_____ mm

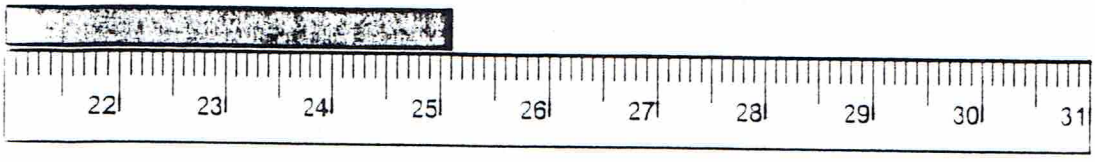

_____ cm
_____ mm

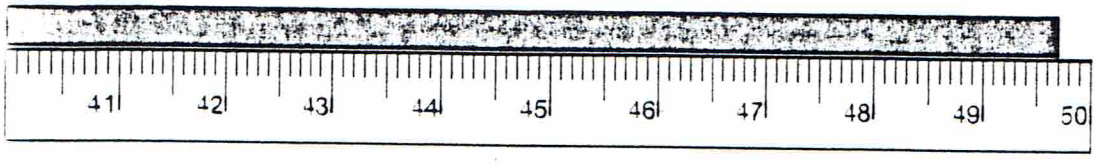

_____ cm
_____ mm

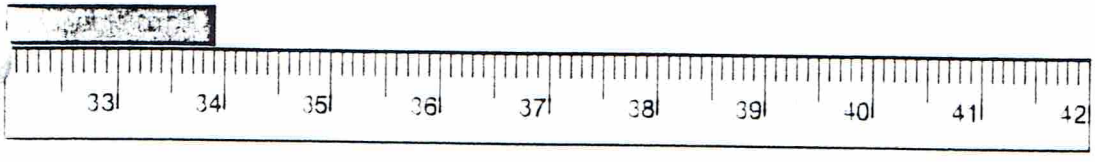

_____ cm
_____ mm

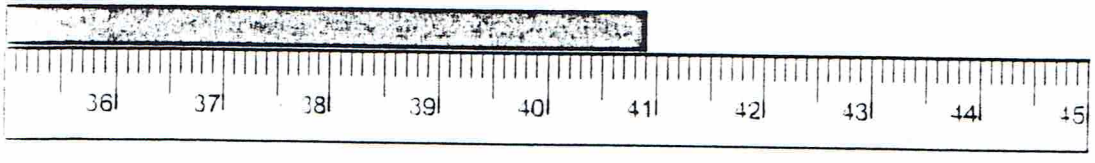

_____ cm
_____ mm

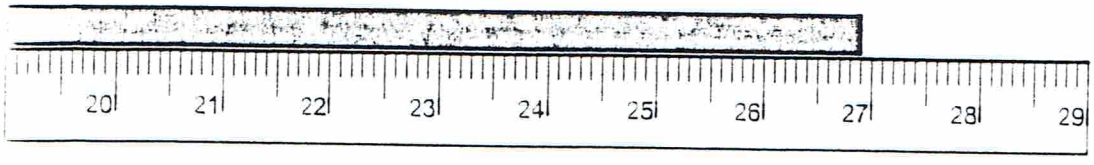

_____ cm
_____ mm

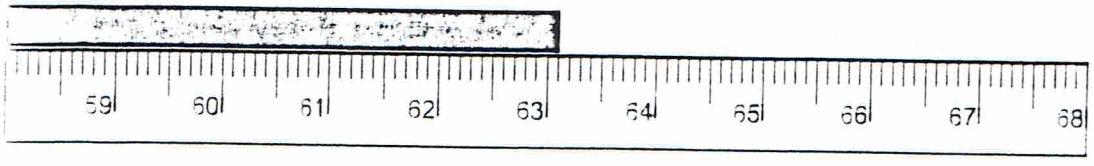

_____ cm
_____ mm

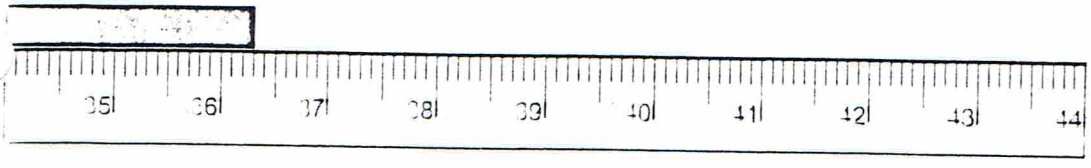

_____ cm
_____ mm

Math-Aids.Com

Name _____ Hour _____ Date _____

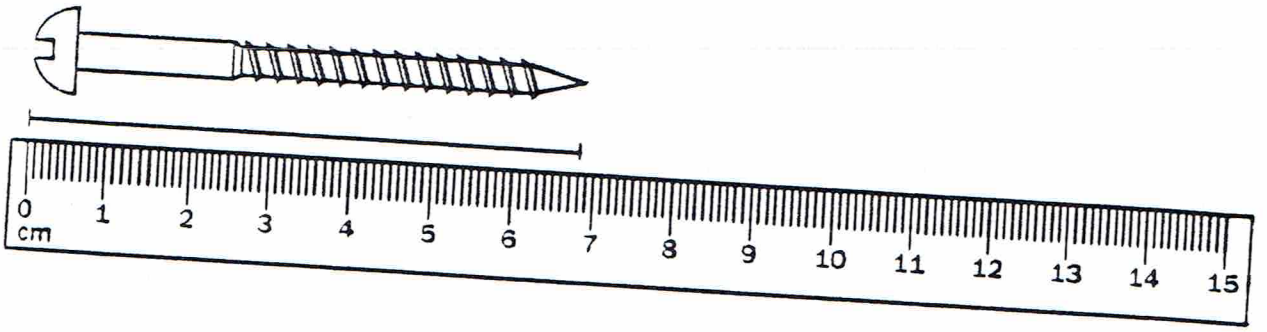

nearest cm = _____ nearest mm = _____

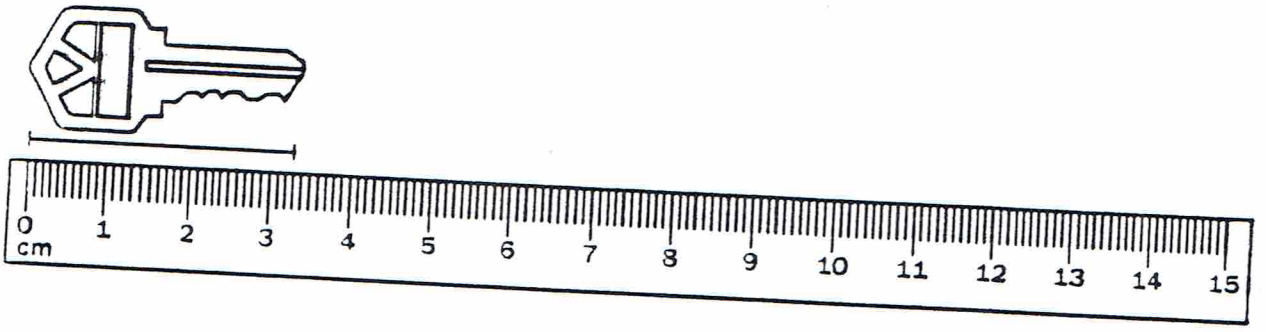

nearest cm = _____ nearest mm = _____

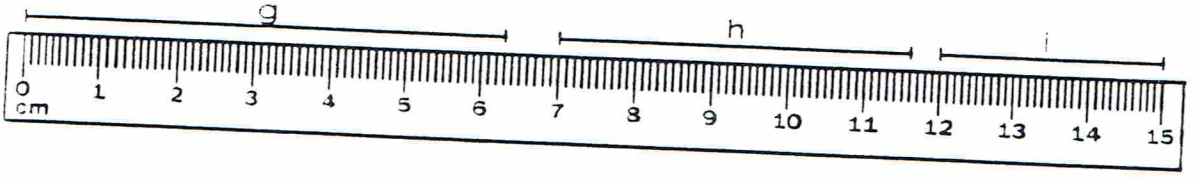

Find the length of line segment g to the nearest centimeter. _____

Find the length of line segment h to the nearest centimeter. _____

Find the length of line segment i to the nearest millimeter. _____

Notes